# Music Theory
# Test for Level Two (Answer Key)

1. **Write the number of beats for the following notes and rests.**
   (6 marks)

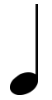 = __1___ beats

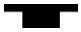 = __4___ beats

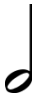 = __2___ beats

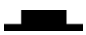 = __2___ beats

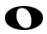 = __4___ beats

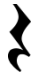 = __1___ beats

2.

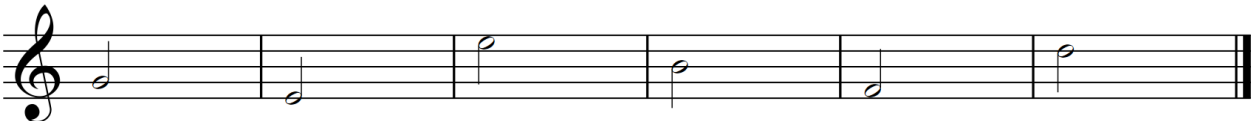

**Change each of the whole notes into half notes by adding a stem.**
   (6 marks)

3. **Answer the following questions:**
   (2 marks)

How many beats are in 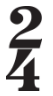 time? ___2_____ beats.

How many beats are in 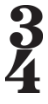 time? ___3_____ beats.

4. **Write the counts to the following pieces**.
(10 marks each = 30 marks total)

(a)

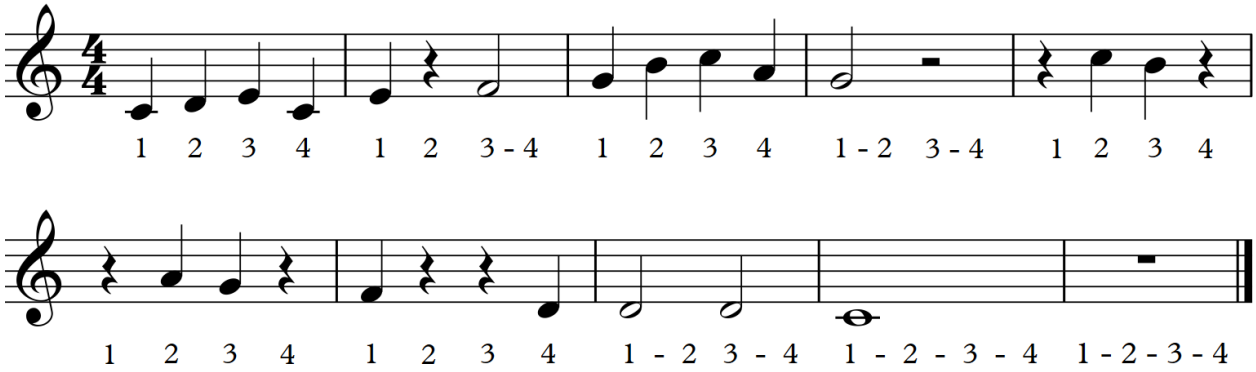


(b)

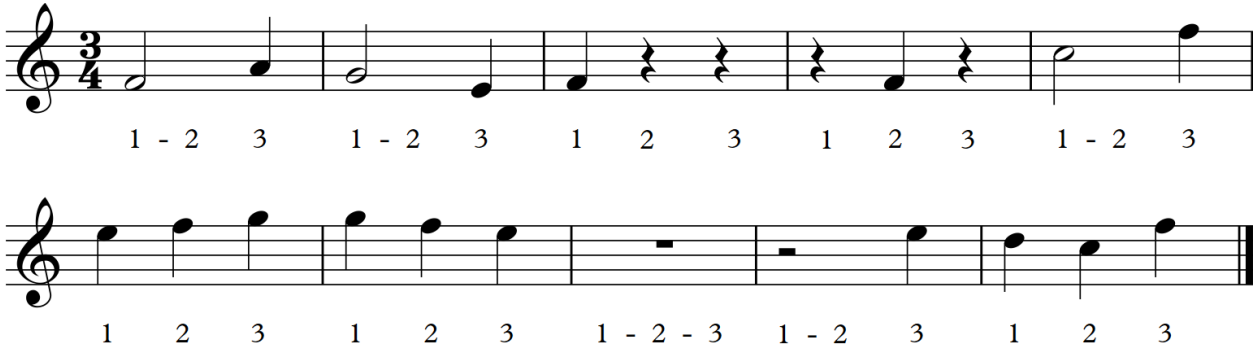


(c)

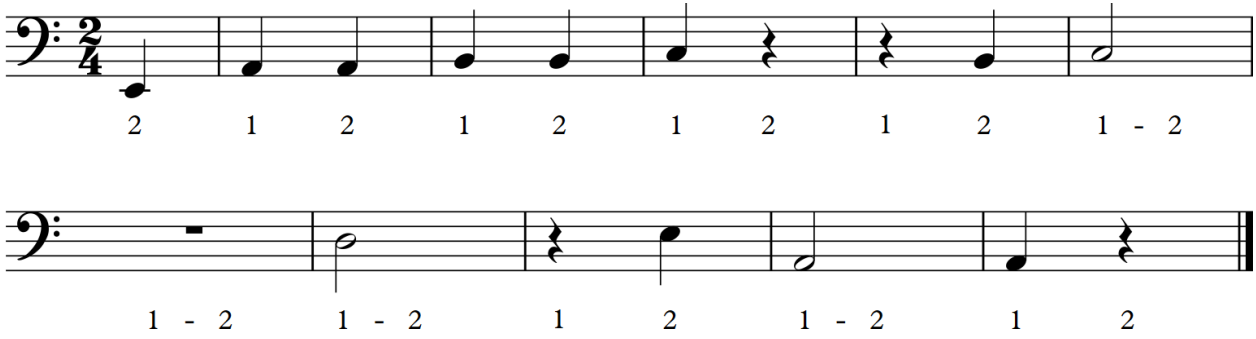

5.

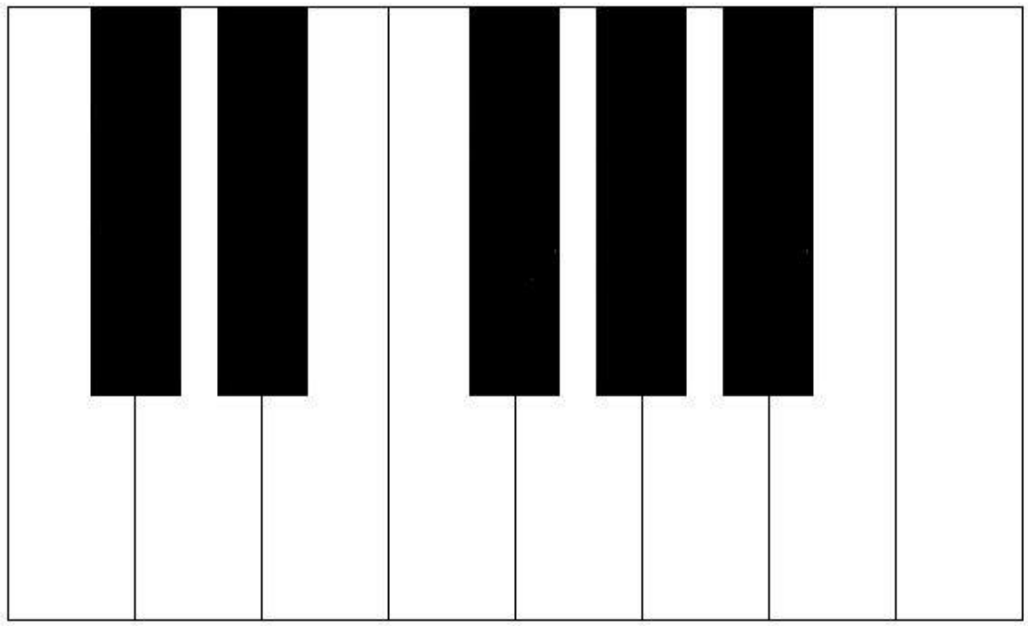

**Name the notes on the keyboard.** (13 marks)

Black keys: C#/Db D#/Eb F#/Gb G#/Ab A#/Bb

White keys: C D E F G A B C

6. **Name the following notes.** (12 marks)

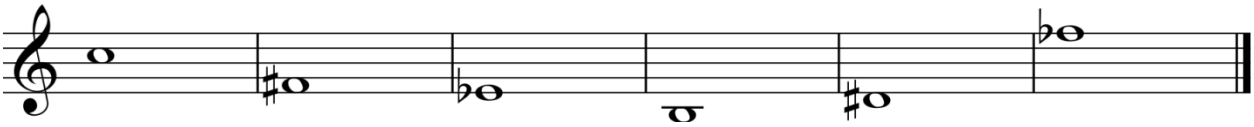

C F# Eb B D# Fb

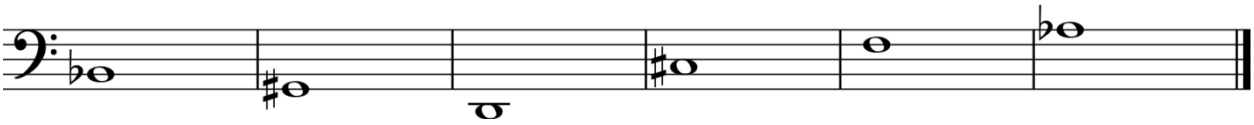

Bb G# D C# F Ab

7. **Label each pair as either a semitone (S) or a tone (T).** (6 marks)

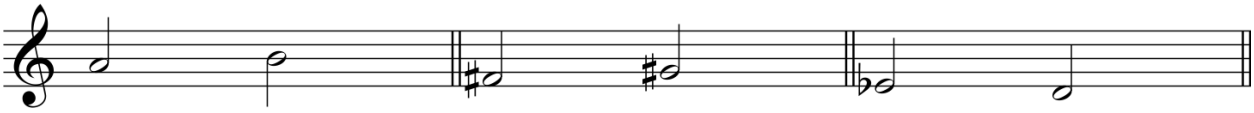

___T___ ___T___ ___S___

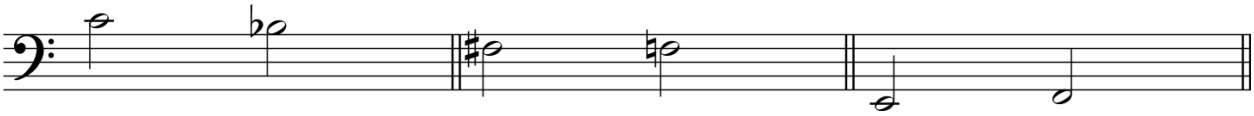

___T___ ___S___ ___S___

8. **Match the definitions to the correct term. Write the number of the correct answer in the blank.** (8 marks)

| | | |
|---|---|---|
| *Presto* | __5__ | 1. Gradually getting louder |
| *Adagio molto* | __8__ | 2. Very soft |
| *Diminuendo* | __7__ | 3. Getting faster |
| *A tempo* | __4__ | 4. Back to the original tempo |
| *Accelerando* | __3__ | 5. Very fast |
| *Rallentando* | __6__ | 6. Getting slower |
| *Pianissimo* | __2__ | 7. Gradually getting softer |
| *Crescendo* | __1__ | 8. Very slow |

9.

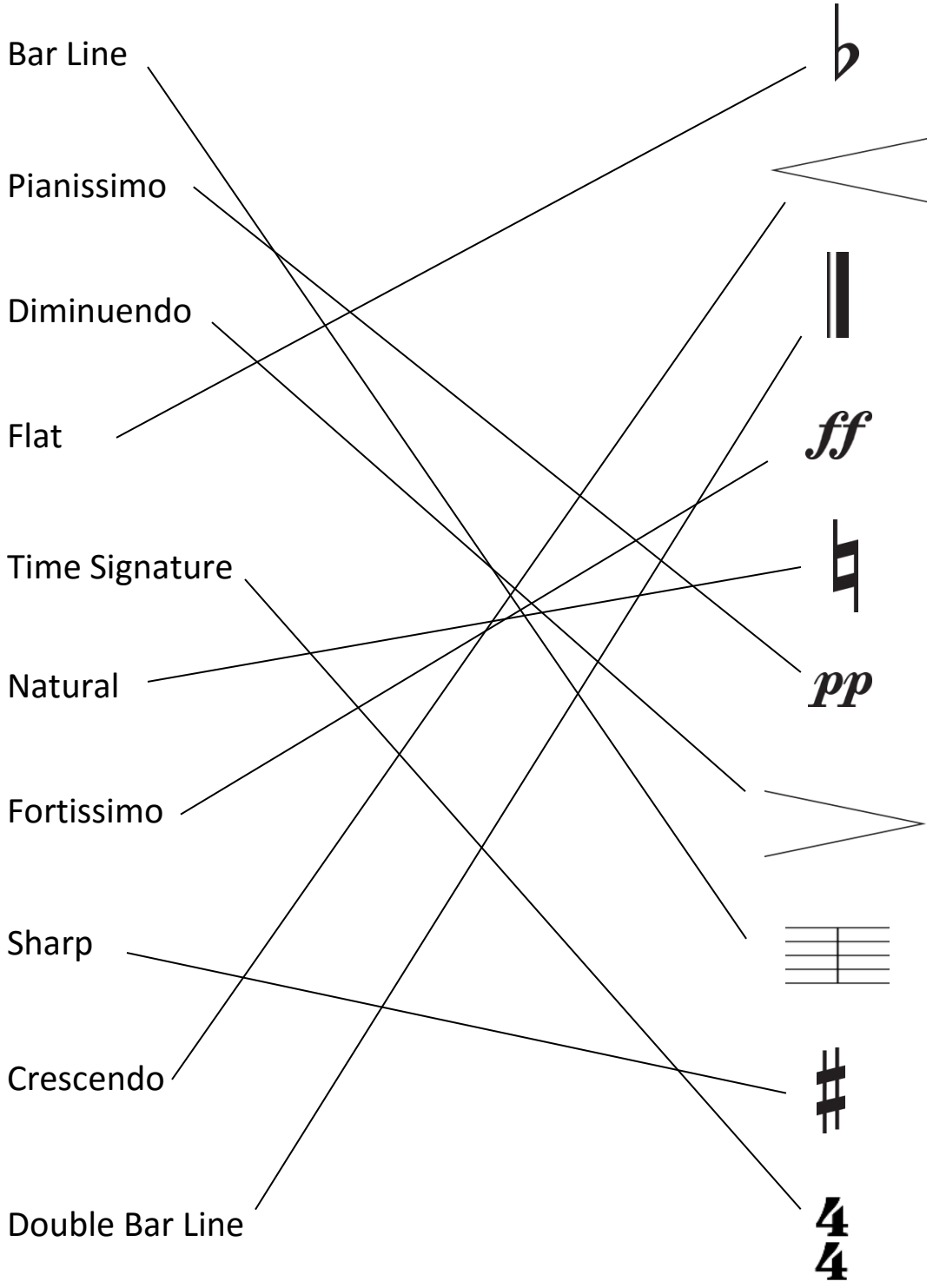

**Match the symbol to the correct term by drawing lines.** (10 marks)

MUSIC THEORY - Answer Sheet LV2

*230-300-3020*