Name: _____

Music Theory
Test for Level Eight

1.

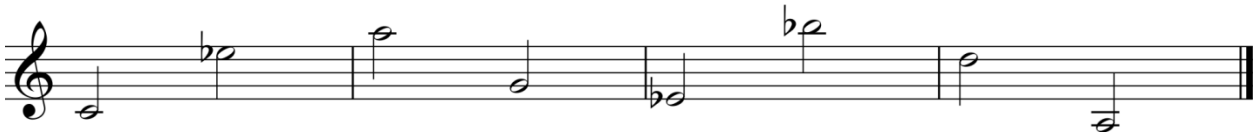

Name the following compound melodic intervals. (8 marks)

_____ _____ _____ _____

2. **Name the given interval. Then, invert the given interval and rename it.**
(12 marks)

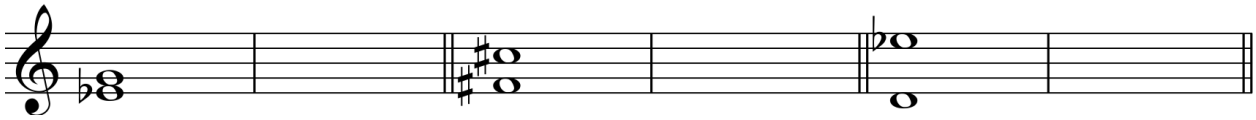

_____ _____ _____ _____ _____ _____

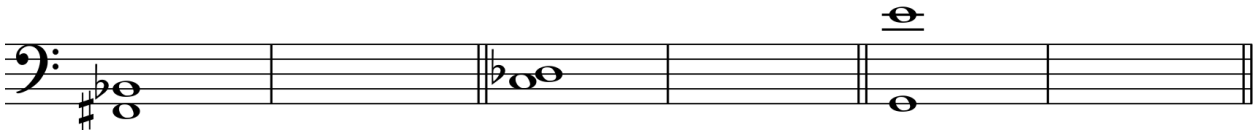

_____ _____ _____ _____ _____ _____

3.

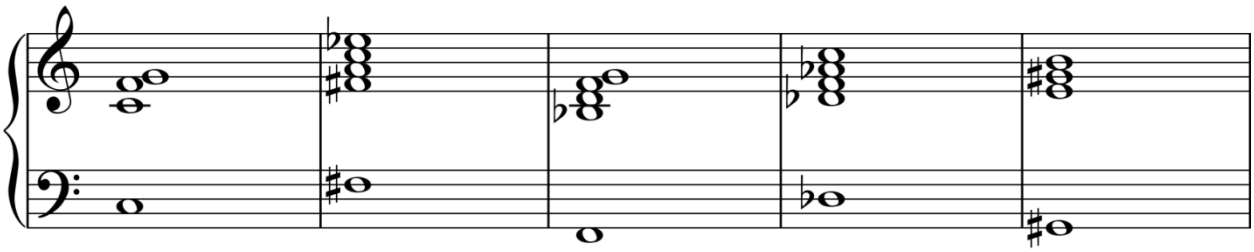

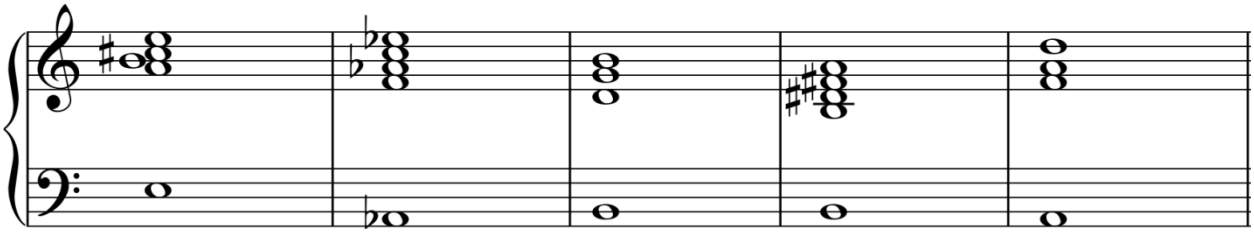

Write chord symbols above the staff that fit the following chords.
(10 marks)

4.

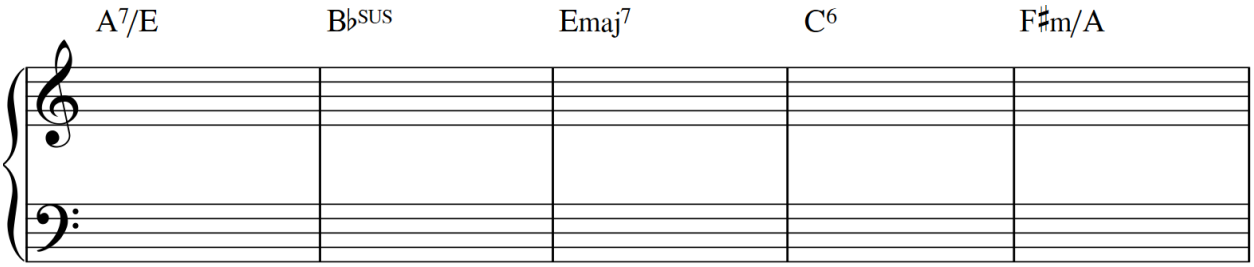

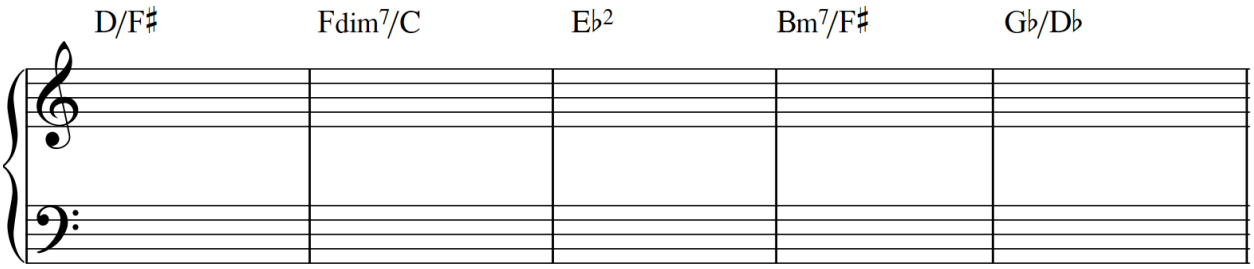

Using whole notes, write chords that fit the chord symbols given.
(10 marks)

5. **In the following piece, the melody is shown on a separate staff above a Grand Staff for the piano part. Write the chords in the piano part by using the chord symbols given.** (40 marks)

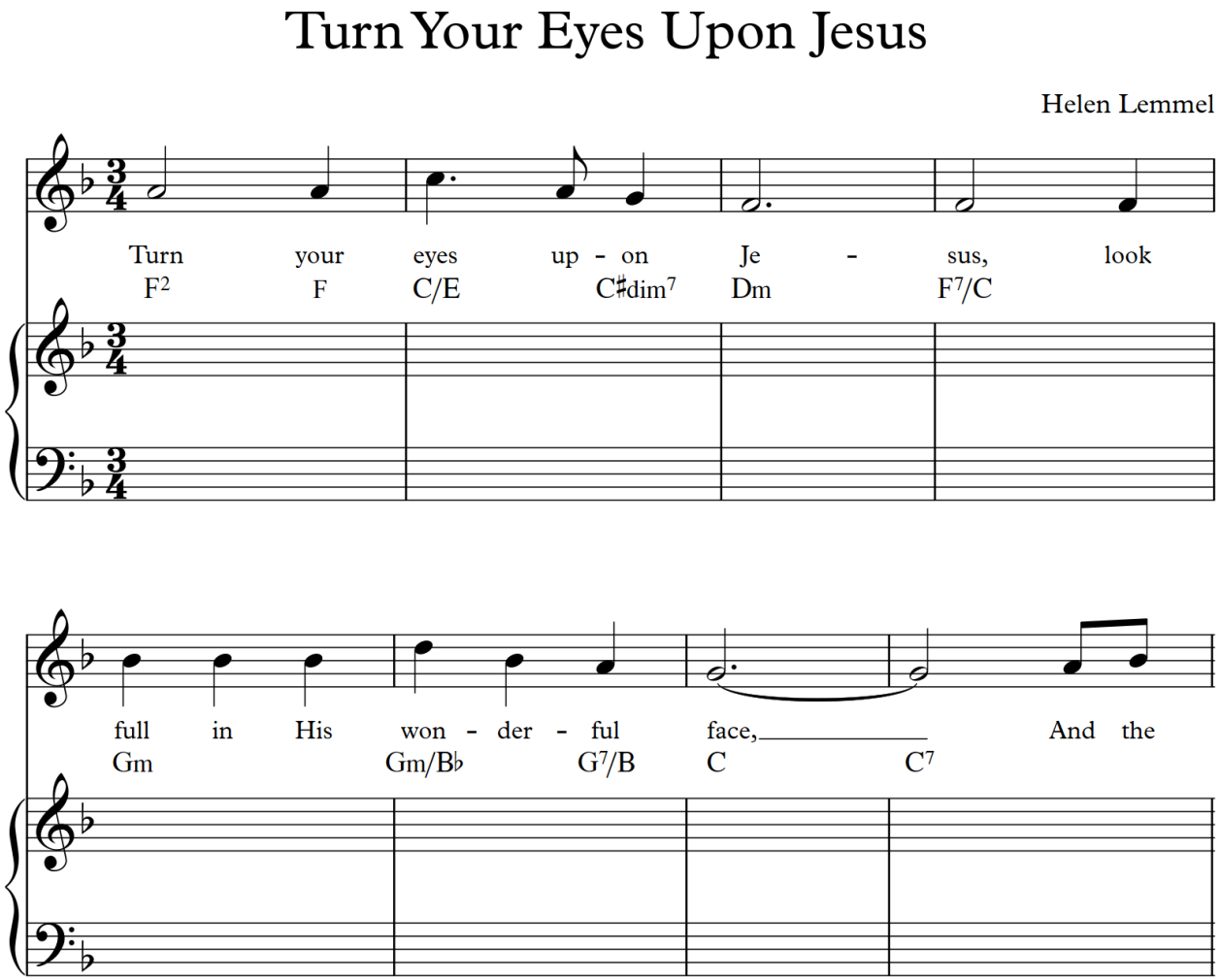

continued on the following page …

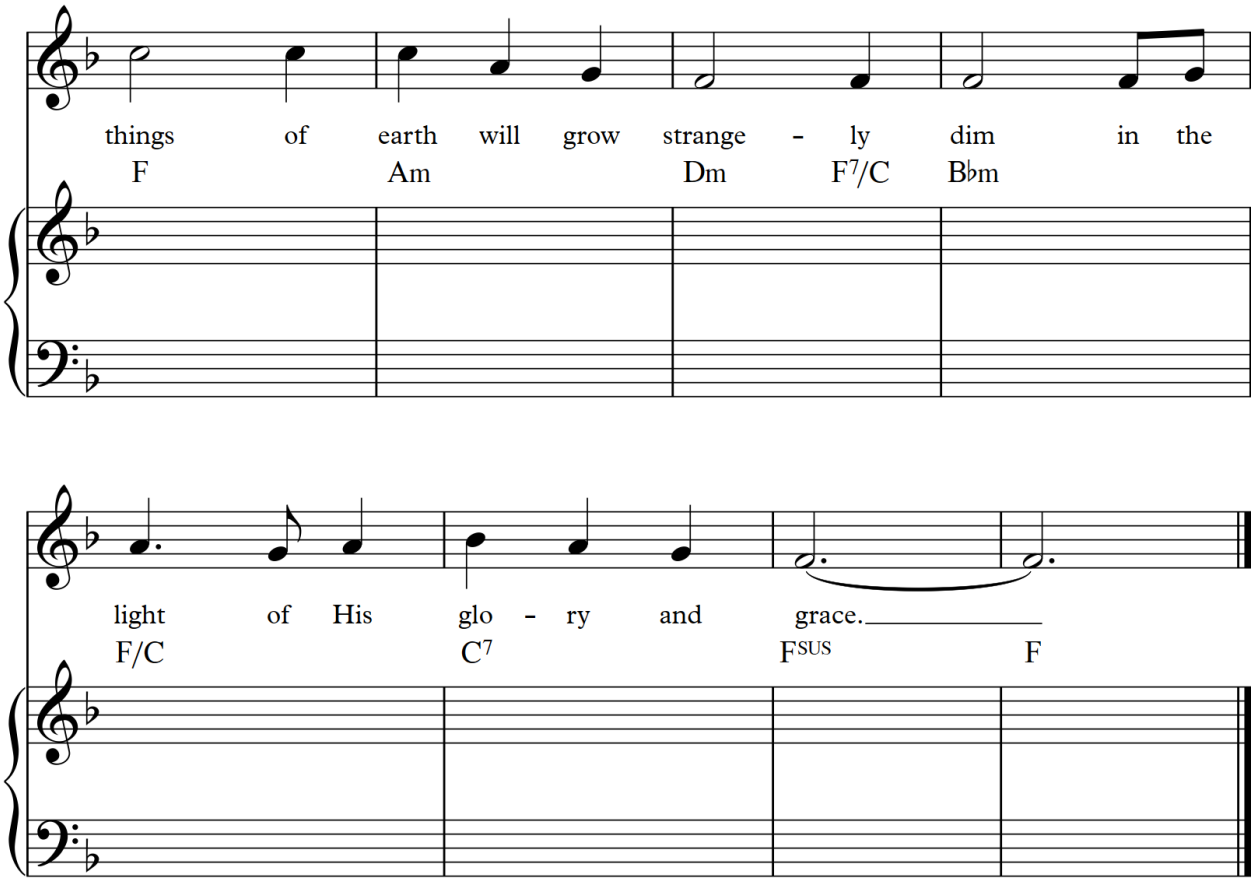

Copyright © 1922, 1950 Singspiration Music.
Used by Permission. CCLI Licence No. 764943

6. **Write in the counts underneath the following examples.** (11 marks total)

(a)

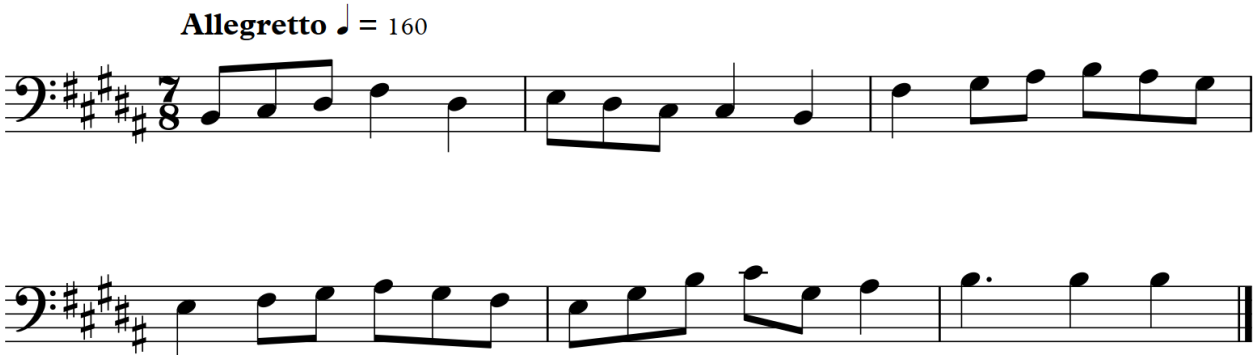

(6 marks)

(b)

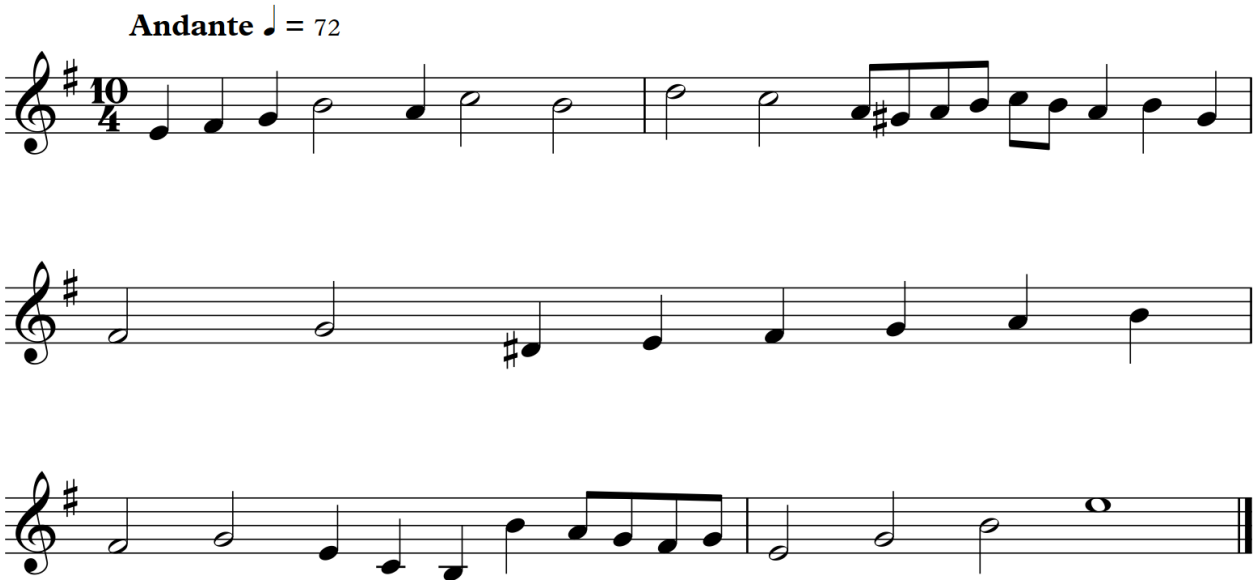

(5 marks)

7. **Match the definitions to the correct term. Write the number of the correct answer in the blank.** (9 marks)

Grandioso	_____	1. Joyfully, humorous
Pesante	_____	2. Dying away (slowing down and getting softer)
Senza sord.	_____	3. Simple
Sempre	_____	4. With a mute
Morendo	_____	5. Grand
Amoroso	_____	6. Always
Con sord.	_____	7. Heavy
Semplice	_____	8. Without a mute
Giocoso	_____	9. Affectionate, loving

MUSIC THEORY - Test LV8

230-300-2080